GREATER COLUMBUS SPORTS COMMISSION

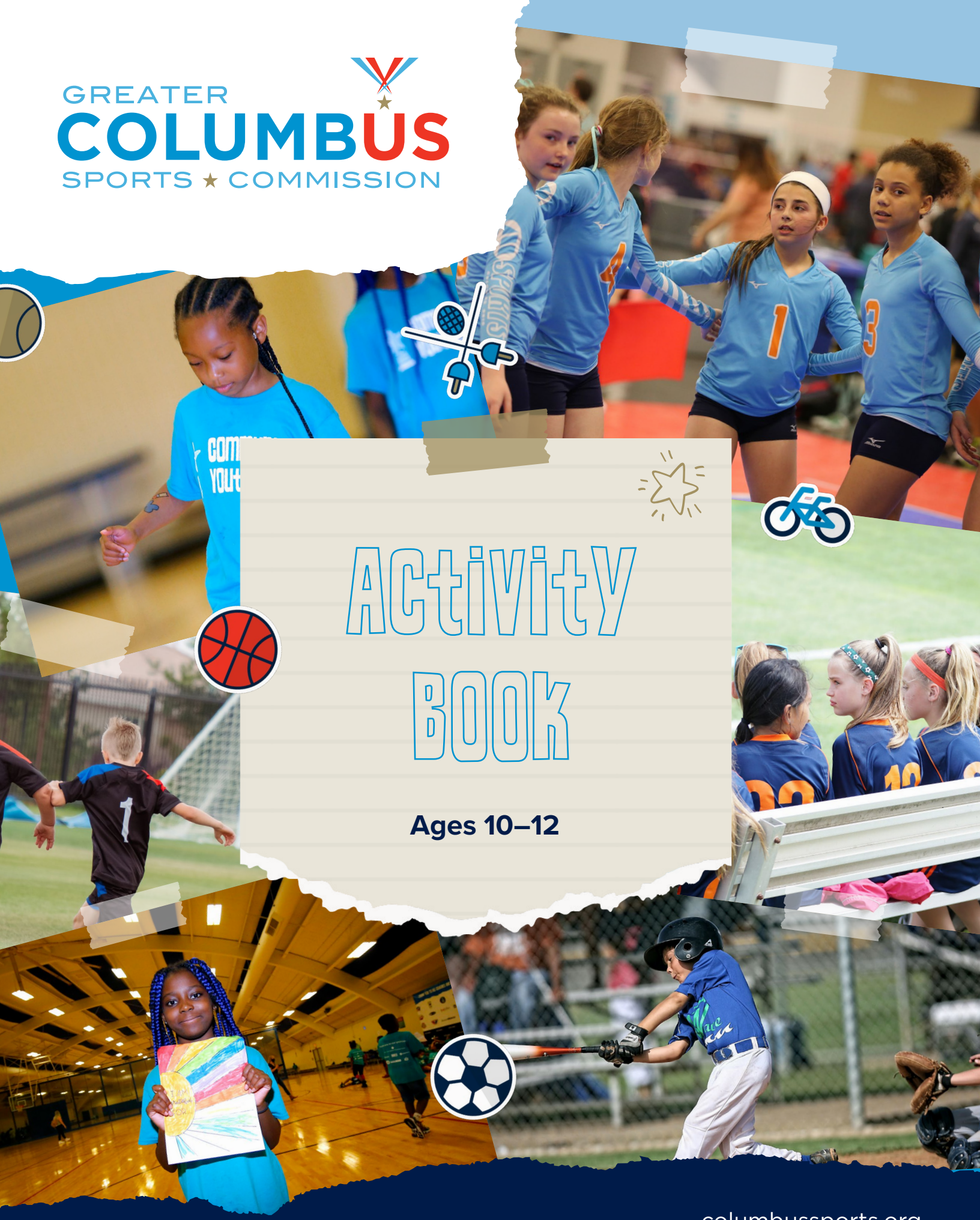

Activity Book

Ages 10–12

columbussports.org

Maze

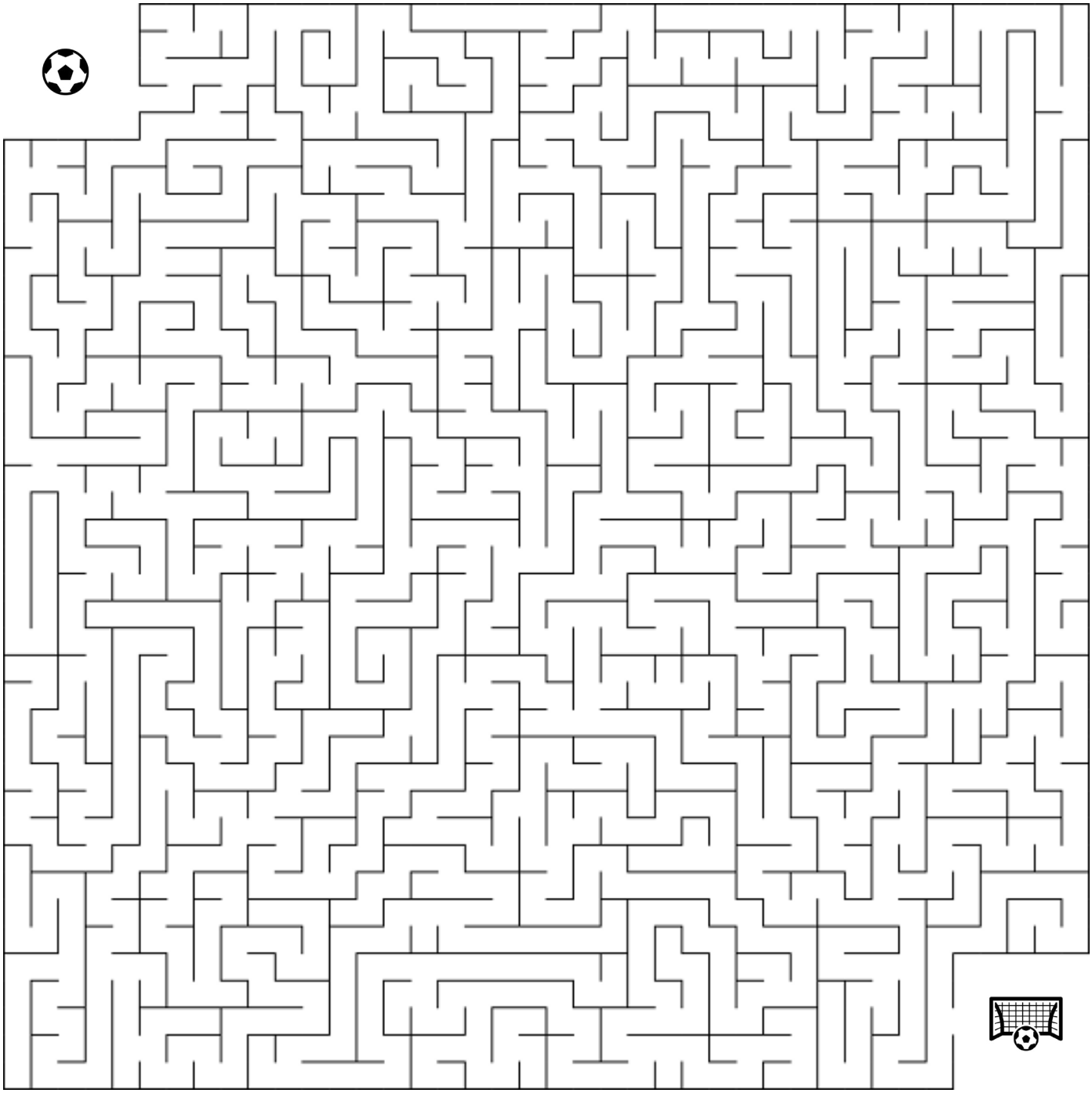

Find your way through the maze to score a goal. Try using a pencil.

Sports Math

Use your math skills to figure out the answers to these problems. You can write your equations on this page if you need to.

1. If the Crew play four home games in May and the scores are:
   - Crew 1-1 Chicago Fire
   - Crew 3-2 Houston Dynamo
   - Crew 4-1 Charlotte FC
   - Crew 5-3 FC Cincinnati

   How many total goals were scored at Lower.com Field in May?

   Answer: _____

2. The NCAA Women's Final Four is in Columbus and they need hotel rooms. The staff needs 215. The four teams need a total 120. The sponsors need 530. ESPN needs 405. VIP fans need 830. If each hotel has 300 rooms, how many hotels will be needed?

   Answer: _____

3. How many points did Blue Jackets D Zach Werenski score over the last four seasons for the Blue Jackets? Here are his stats during those years. *Hint: hockey points are calculated by adding goals and assists together.*

2018-19	11 goals, 33 assists
2019-20	20 goals, 21 assists
2020-21	7 goals, 13 assists
2021-22	11 goals, 37 assists

   Answer: _____

4. What's Connor Marabell's batting average if he has 150 hits in 500 at-bats for the Clippers this season?

   Answer: _____

5. A football game has four quarters of 15 minutes each. If the game clock says there's 8:24 left in 3rd quarter of the Buckeyes vs. Badgers game, how much time is left in the game?

   Answer: _____

6. You go to the concession stand with two $20 bills. Hot dogs cost $4. Fruits cost $2. Snacks cost $1. Drinks cost $3. Put together a list of what you would buy for you and three friends without having any money left over.

   Answer: _____

7. You and your family have a busy day. You start the day at Berliner Athletic Complex for Community Youth Camp. Then you drive 3.4 miles to Nationwide Arena to get your sibling a Blue Jackets shirt at the team store. You're all hungry so you drive 2.0 miles to Cap City Fine Diner in Grandview. It's almost first pitch at Huntington Park so you drive 1.9 miles to see the Clippers play. How many miles did you drive?

   Answer: _____

Draw These Logos

Use your artistic skills to see if you can recreate these local team and school logos in the blank space below.

Word Search

Look for these words and circle, highlight or cross them out as you find them.

Baseball
Basketball
Big Red
Blue Jackets
Buckeyes
Captain
Championship
Clippers
Columbus
Comets
Crew
Eagles
Final Four
Football
Goal
Hockey
Hoop
Lower.com Field
Nationwide Arena
NCAA
Panthers
Touchdown

X	X	Y	F	I	L	L	P	D	Q	P	B	B	P	H	N	R	S	V	Q	O	C	V	W	C
D	O	O	S	Q	G	L	E	I	A	D	W	L	P	D	O	E	E	H	N	W	D	A	T	Z
P	L	R	J	R	F	R	A	N	K	M	B	L	G	N	L	C	Z	S	D	L	M	L	P	C
I	B	E	H	W	G	E	T	B	R	L	W	P	T	G	F	V	K	J	T	S	Y	B	A	C
B	T	W	I	I	J	H	G	C	E	M	K	V	A	N	J	V	E	E	R	E	L	R	M	H
P	E	K	B	F	E	B	L	N	N	S	Q	E	L	B	F	J	S	R	Y	S	M	U	P	A
W	O	O	W	R	M	I	G	Y	J	N	A	D	L	Z	J	M	T	O	Z	C	J	O	U	M
I	U	X	S	X	P	O	G	W	H	M	W	B	A	K	B	J	J	B	B	G	F	O	C	P
O	J	X	A	P	L	R	C	O	R	A	L	F	B	P	U	C	W	Z	Z	Y	U	W	G	I
B	O	D	E	K	A	I	J	R	N	L	I	K	T	G	S	S	W	S	W	K	E	L	G	O
Z	U	R	H	W	O	U	L	O	E	N	F	N	E	P	W	D	Y	E	G	E	V	F	G	N
C	S	C	U	Z	G	N	U	D	A	W	E	B	K	B	L	U	E	J	A	C	K	E	T	S
X	J	N	K	S	Z	H	A	L	F	X	O	P	S	N	W	E	A	V	K	H	T	U	T	H
Q	E	S	H	E	K	J	F	J	R	W	H	L	A	M	S	U	D	U	K	J	C	C	M	I
B	D	D	Y	F	Y	O	D	J	D	B	H	M	B	X	R	W	C	E	Z	N	A	R	C	P
D	D	K	G	A	U	E	M	F	Y	R	O	K	P	D	O	Z	V	S	W	U	P	F	G	V
K	P	K	P	R	C	U	S	S	E	C	Q	L	T	O	W	N	A	O	X	F	T	T	Q	E
K	O	N	B	S	Q	Y	F	I	C	G	K	R	D	U	A	S	D	R	M	Q	A	Y	V	H
V	A	N	E	R	A	E	D	I	W	N	O	I	T	A	N	H	T	S	W	W	I	V	H	V
E	F	N	R	A	O	L	X	N	E	P	Y	G	M	W	C	C	H	K	Q	G	N	R	O	I
J	F	O	O	T	B	A	L	L	R	W	V	L	W	U	M	C	A	M	N	H	Z	O	Q	V
Z	D	S	U	B	M	U	L	O	C	O	L	P	O	D	Z	V	I	A	E	D	Y	G	N	B
R	J	D	G	F	X	J	K	L	X	P	C	T	Q	Y	W	U	S	D	R	R	K	R	G	J
T	P	E	J	Q	X	A	O	G	D	M	Y	C	H	O	O	P	W	B	K	R	P	T	P	O
E	C	Z	F	W	Q	O	F	Y	S	S	R	X	B	D	J	I	W	Z	D	M	M	R	C	I

Start your own team

Ever think about starting your own team?
Use your imagination here to set up your team for success!

What sport do they play? _____

What league do they play in? _____

What's the name of their home arena? _____

What are their colors? _____

Now give them a name _____

Who is their best player? _____

Pick a neighborhood/city from this list or make up your own:

Bexley
Downtown
Clintonville
Columbus
Dublin
Gahanna
German Village
Grandview
Grove City
Hilliard
Italian Village
New Albany
Newark
Obetz
Ohio
Pataskala
Powell
Pickerington
Reynoldsburg
Short North
Upper Arlington
Westerville
Worthington

Pick a team name from this column or make up your own:

Big Red
Bishops
Blue Birds
Blue Jackets
Buckeyes
Cardinals
Chill
Clippers
Comets
Crew
Dragons
Eagles
Golden Seals
Jets
Kings
Pacesetters
Panthers
Quest
Queens
Red Birds
Senators

Draw their logo here:

Creative Time

Use this page to get creative. Draw a ball, bat, cleats or other sports equipment. Make a list of your favorite athletes or teams. Just doodle. Rip it out and make a paper airplane. This page is yours to do whatever you want.

Creative Time

Use this page to get creative. Draw a ball, bat, cleats or other sports equipment. Make a list of your favorite athletes or teams. Just doodle. Rip it out and make a paper airplane. This page is yours to do whatever you want.

Columbus Sports Favorites

Fill in your favorite thing about sports – teams, athletes and what you like to play!

Who's your favorite team that plays in the Columbus area? _____

What sport do they play? _____

What other teams do you like? _____

Who's your favorite player on a Columbus team? _____

What team do they play for? _____

What number do they wear? _____

What position do they play? _____

What do you like about them? _____

What's your favorite sport to watch? _____

What's your favorite sport to play? _____

What other sports do you play? _____

What do you like about sports? _____

Word Scramble

Unscramble these to reveal words with sports or Columbus connections.

WPREO LAYP _____

ALOG _____

TEASK _____

UYMOTMCIN PCU _____

SKJTECA _____

NGOUTTNIHN KPRA _____

IHOO TSAET _____

RWCE _____

TYUOH PCMA _____

INADIWEONT RAAEN _____

RIESLPCP _____

LBOUSCMU _____

Photo Challenge

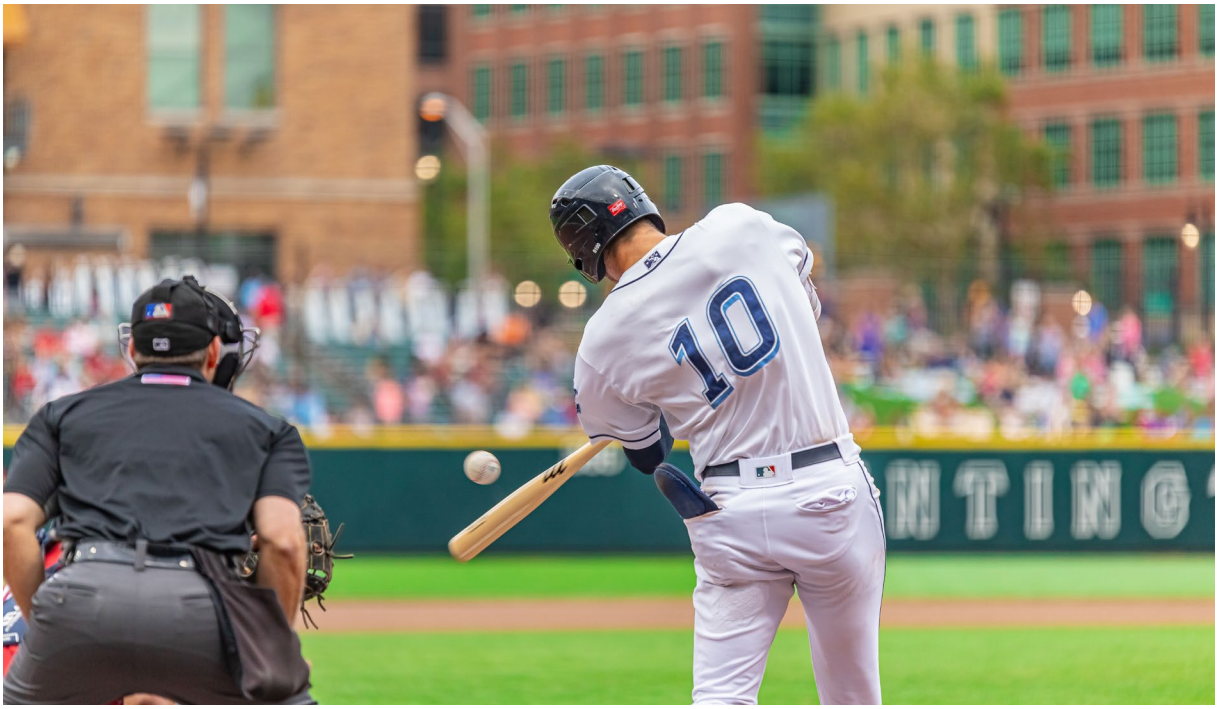

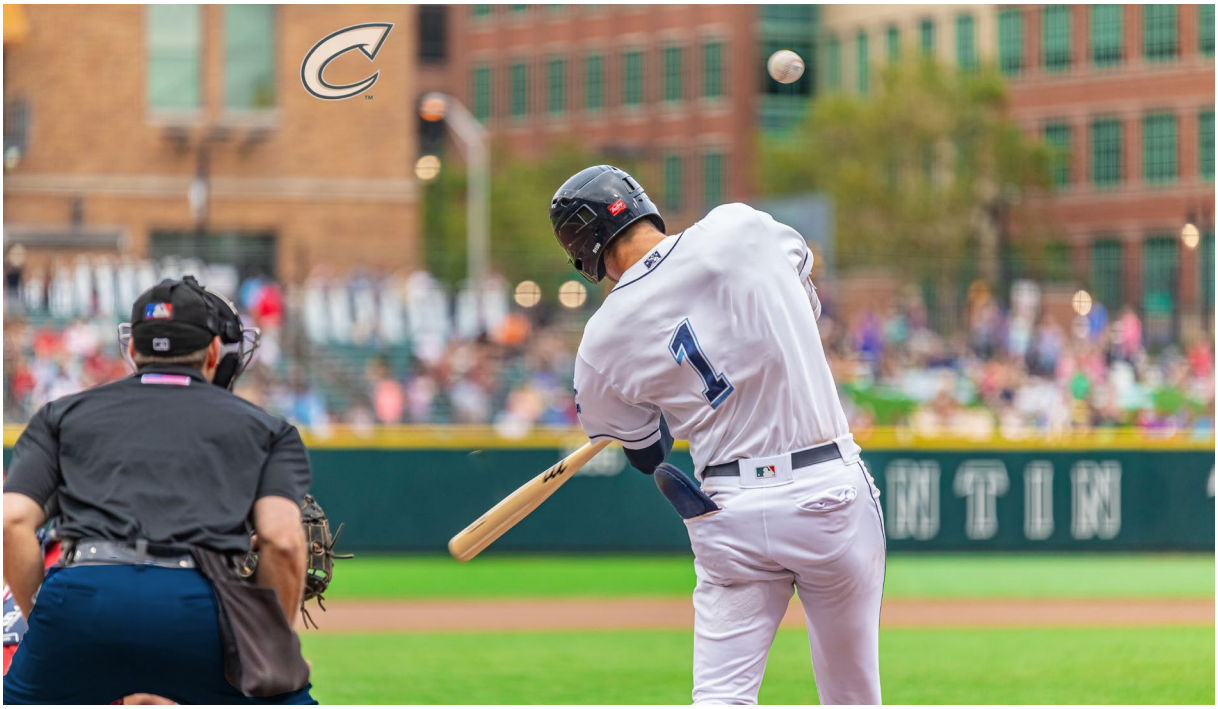

What's different between these two photos?
There are five differences, circle each one you notice.

Photo Challenge

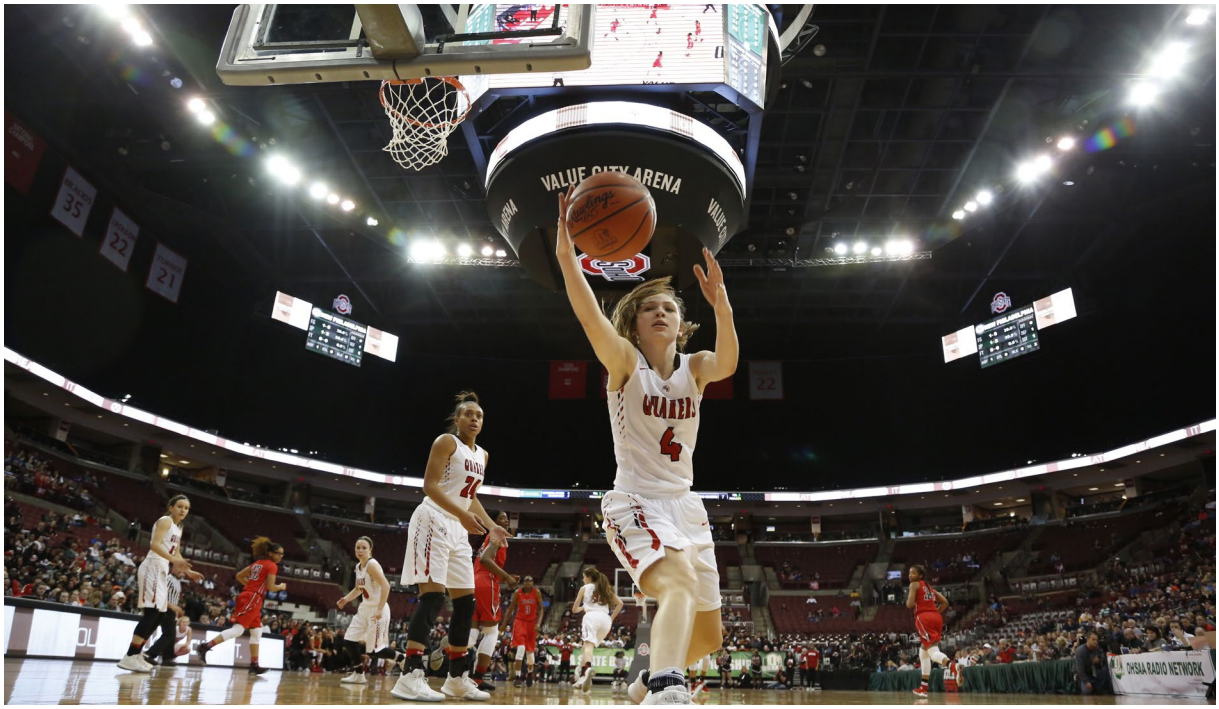

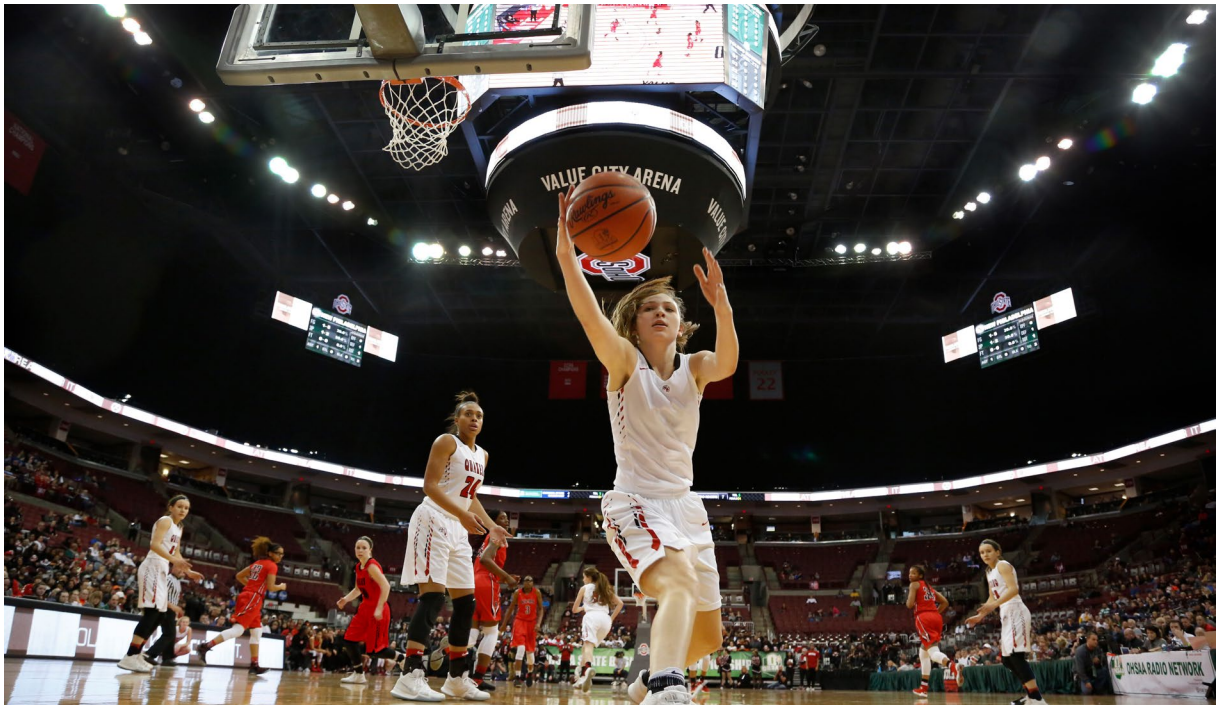

What's different between these two photos?
There are five differences, circle each one you notice.

Photo Challenge

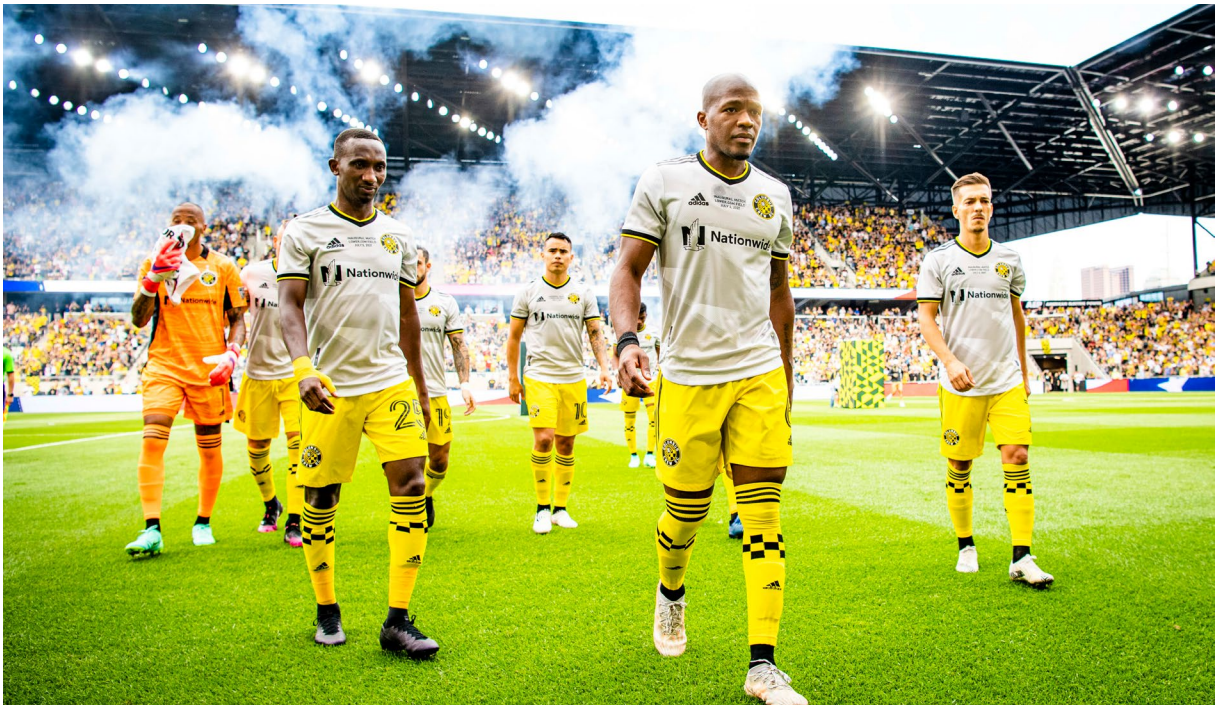

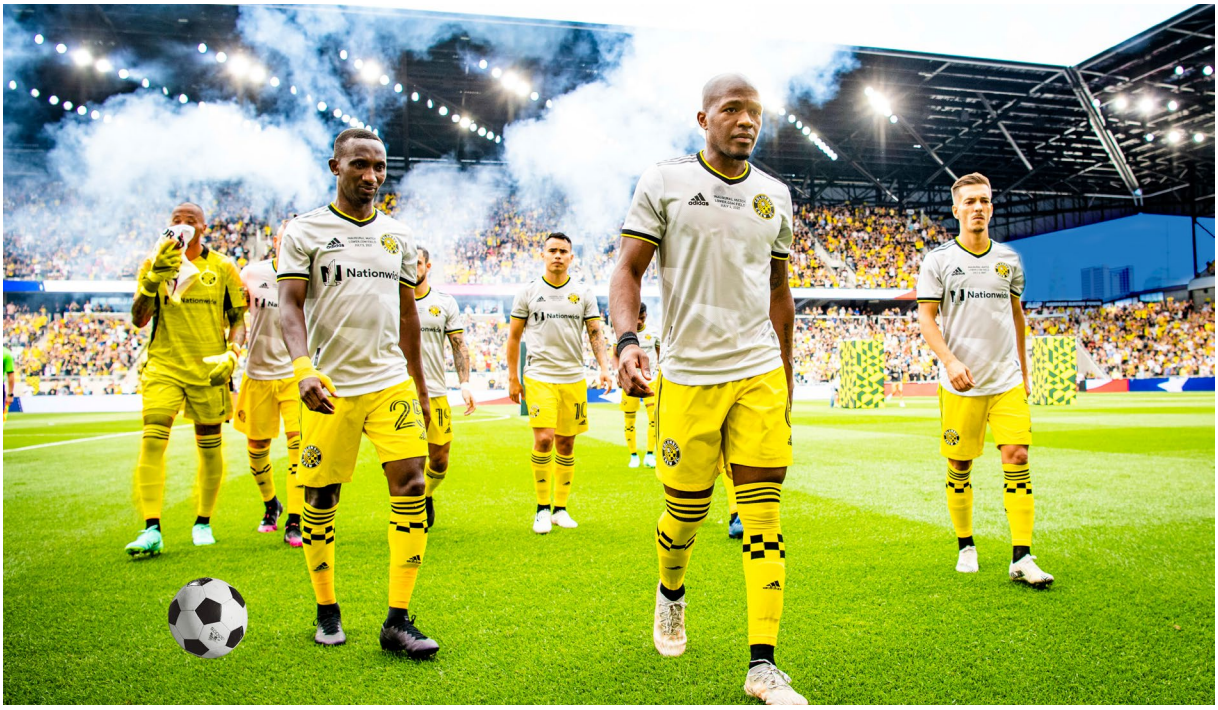

What's different between these two photos?
There are five differences, circle each one you notice.

Answer Guide

Maze

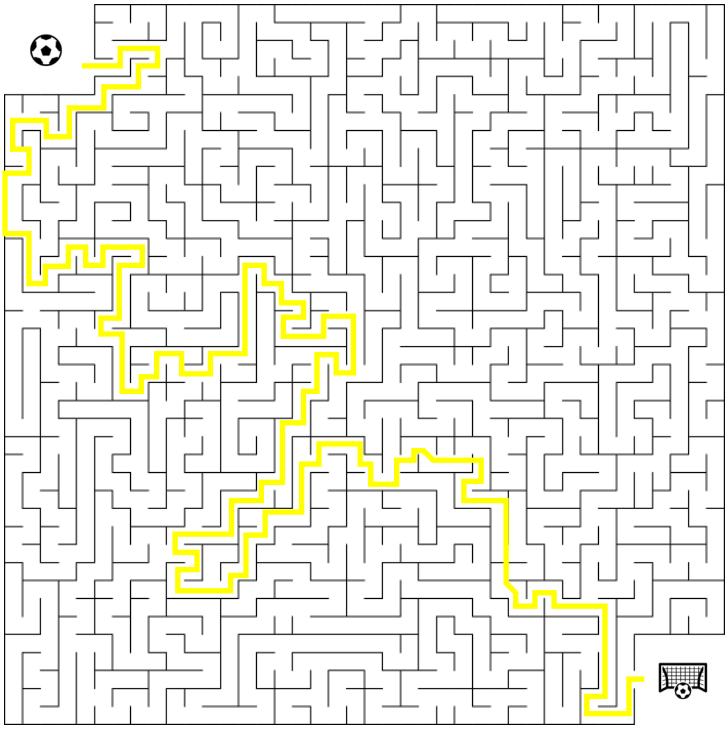

Columbus Sports Math

1. 20 total goals, the Crew scored 13 and gave up 7; **2.** Seven hotels (2,100 rooms); **3.** 153 points; **4.** .300 batting average; **5.** 23 minutes and 24 seconds; **6.** There are multiple right answers here, check your math; **7.** 7.3 miles driven

Word Search

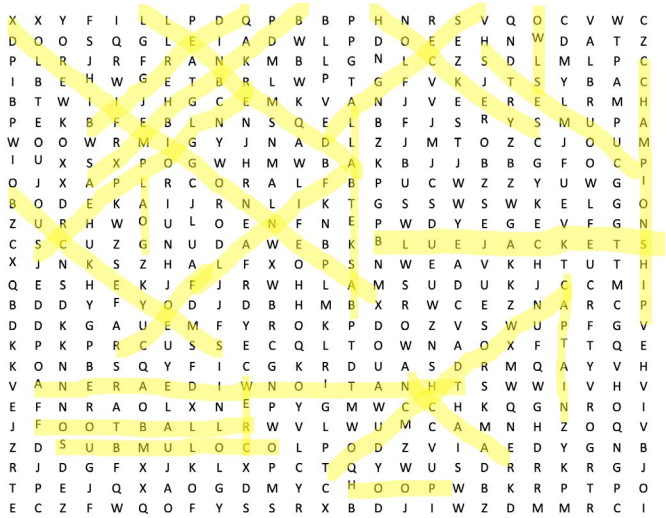

Word Scramble

POWER PLAY
SKATE
LOWER.COM FIELD
COMMUNITY CUP
JACKETS
HUNTINGTON PARK
OHIO STATE
CREW
HOME RUN
YOUTH CAMP
NATIONWIDE ARENA
PRIDE
CLIPPERS
COLUMBUS

Photo Challenge

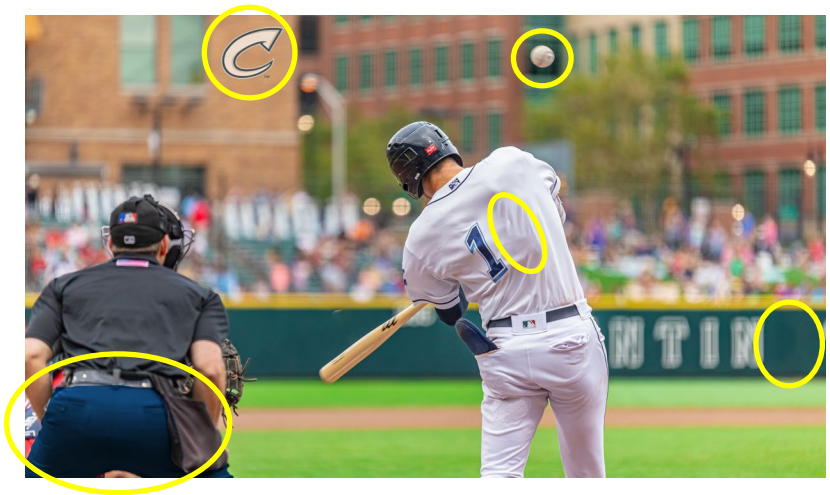

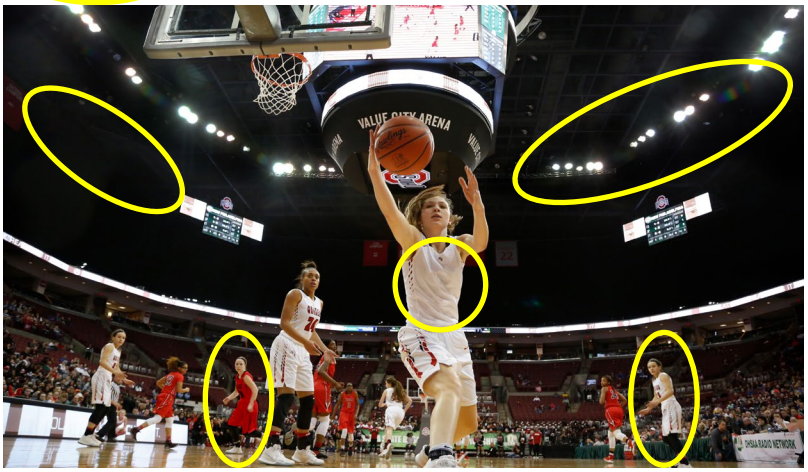

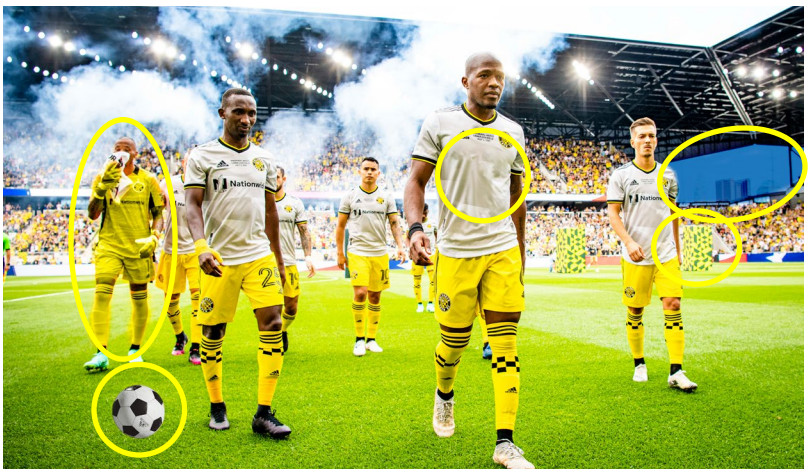

GREATER
COLUMBUS
SPORTS ★ COMMISSION

Come play with US!
columbussports.org