GREATER COLUMBUS SPORTS COMMISSION

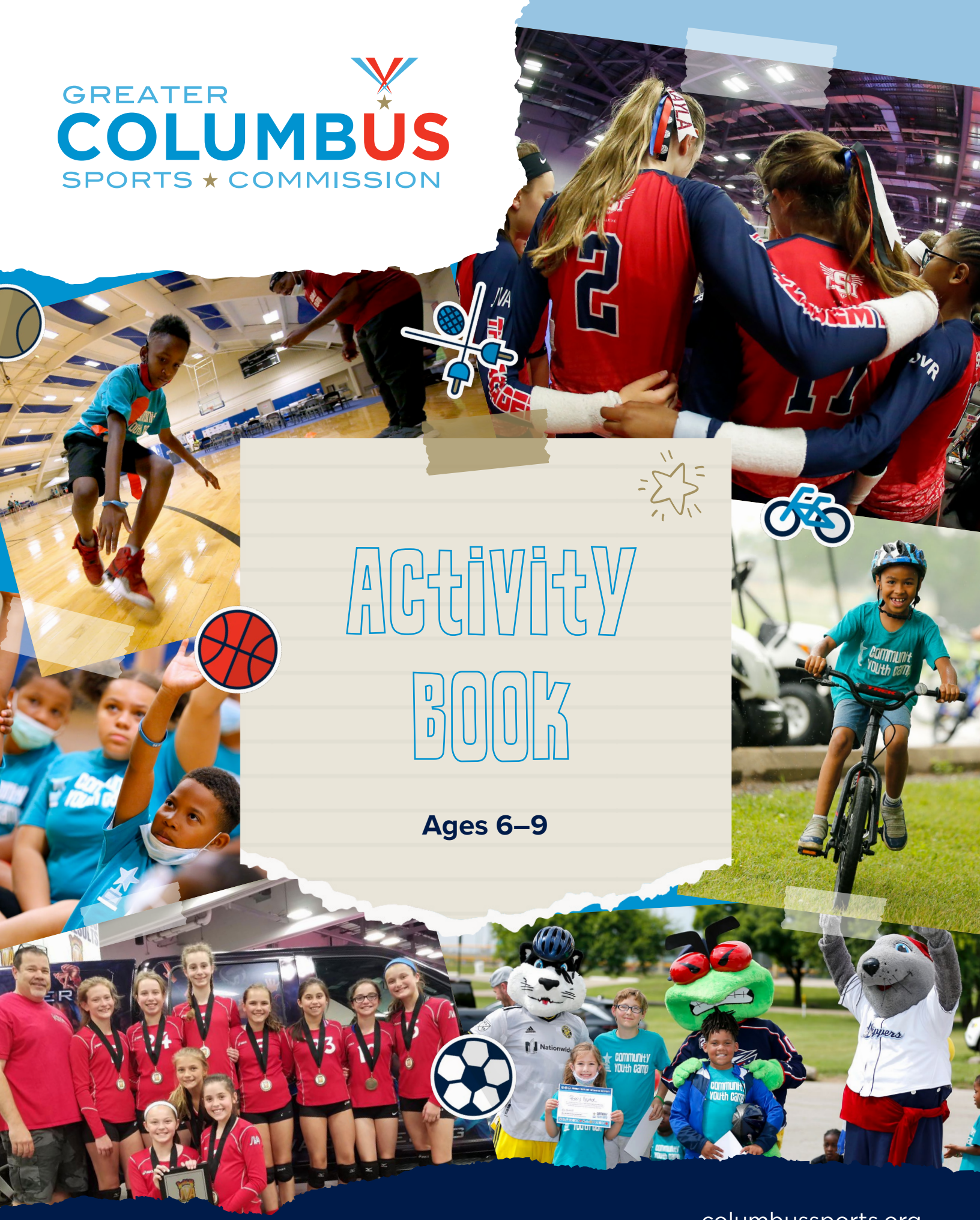

Activity Book

Ages 6–9

columbussports.org

Maze

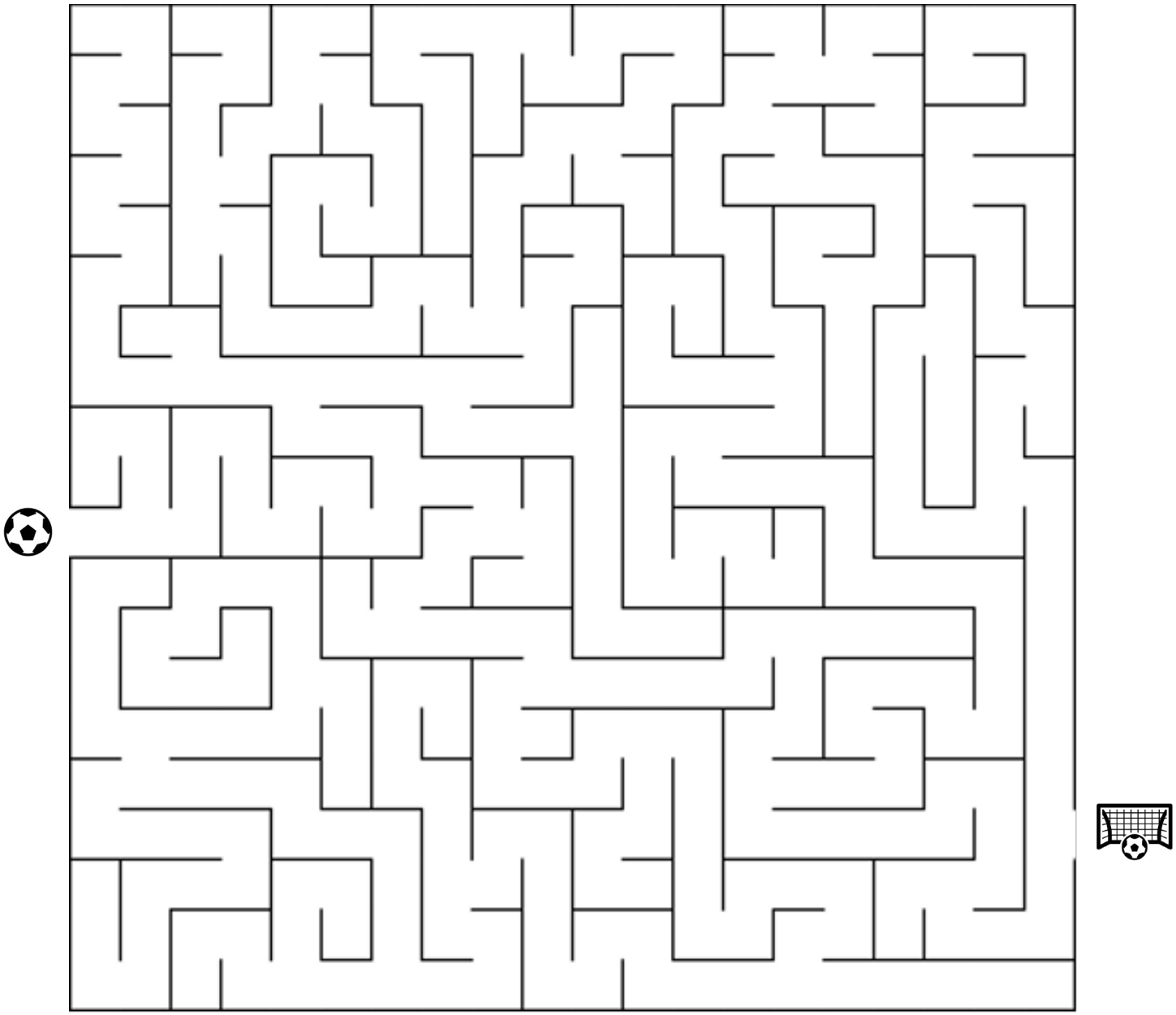

Find your way through the maze to score a goal. Try using a pencil.

Sports Math

Use your math skills to figure out the answers to these problems. You can write your equations on this page if you need to.

1. If the Crew play four home games in May and the scores are:
   - Crew 1-0 Chicago Fire
   - Crew 3-2 Houston Dynamo
   - Crew 1-1 Charlotte FC
   - Crew 5-0 FC Cincinnati

   How many goals did the Crew score at Lower.com Field in May?

   Answer: _____

2. The NCAA Women's Final Four is in Columbus. Between the staff, teams, coaches and officials they need 320 hotel rooms. How many hotels will they fill up if each hotel has 80 rooms?

   Answer: _____

3. How many goals did Blue Jackets RW Patrik Laine score in the 2021-22 season? Here's how he did each month: 3 in October, 0 in November, 1 in December, 6 in January, 9 in February, 6 in March, 1 in April

   Answer: _____

4. If Gabriel Arias gets 15 hits in 40 at-bats for the Clippers, what's his batting average? *Hint: Batting average is number of hits divided by number of at-bats*

   Answer: _____

5. If the game clock says there's 2:20 left in the Buckeyes vs. Badgers game, how much time is left in seconds?

   Answer: _____

6. If your parent sends you to the concession stand with $10 and hot dogs cost $1.50, how many hot dogs can you buy? How much money will you have left over?

   Answer: _____

7. The Scioto Trail is 10 miles long. If you ride your bike the length of the trail twice, how long did you go?

   Answer: _____

Color in Local Logos

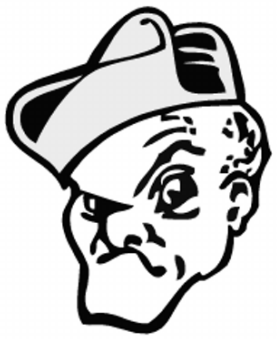

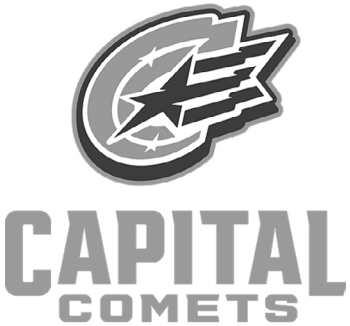

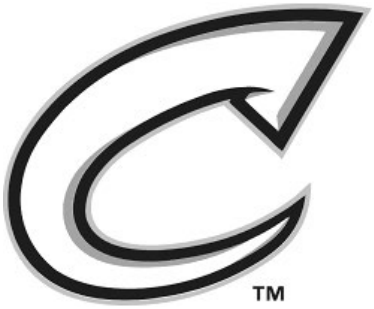

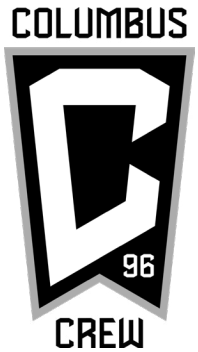

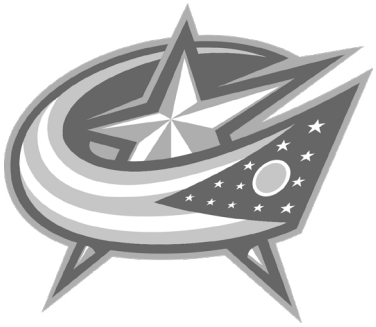

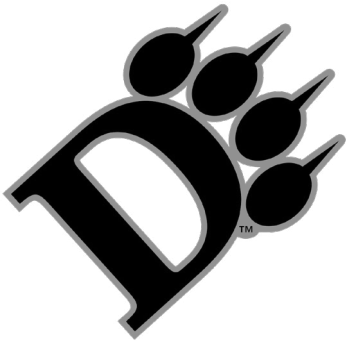

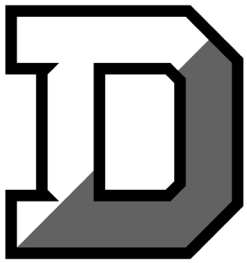

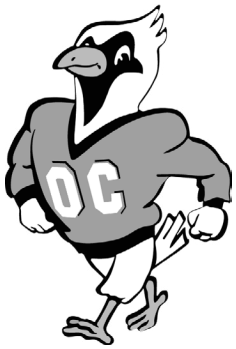

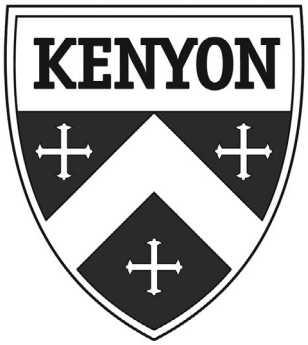

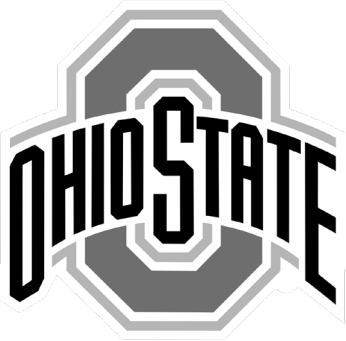

Color in these local team logos however you like. You can go with their normal colors or mix it up and try something new!

Word Search

Look for these words and cross them out as you find them.

ARENA
BASEBALL
BASKETBALL
BIG RED
BLUE JACKETS
BUCKEYES
CHAMPIONS
CLIPPERS
COLUMBUS
COMETS
CREW
EAGLES
FIELD
FOOTBALL
HOCKEY
OHIO
PANTHERS
STADIUM

K	R	L	B	L	U	E	J	A	C	K	E	T	S
L	Y	O	E	U	K	B	A	S	E	B	A	L	L
Y	E	I	O	E	M	C	O	M	E	T	S	O	E
L	M	A	U	L	A	B	S	T	A	D	I	U	M
L	O	H	I	O	R	G	E	C	E	Y	C	A	L
A	H	O	C	K	E	Y	L	S	U	W	R	E	D
B	C	A	P	A	N	T	H	E	R	S	E	S	E
T	E	C	O	L	A	E	L	F	S	B	W	R	R
E	E	B	W	T	C	L	I	P	P	E	R	S	G
K	C	O	L	U	M	B	U	S	K	S	L	I	I
S	S	U	S	M	O	F	I	E	L	D	H	U	B
A	U	L	C	H	A	M	P	I	O	N	S	C	S
B	G	P	N	K	F	O	O	T	B	A	L	L	S
M	O	B	U	C	K	E	Y	E	S	K	E	S	L

Start your own team

Ever think about starting your own team?
Use your imagination here to set up your team for success!

What sport do they play? _____

What league do they play in? _____

What's the name of their home arena? _____

What are their colors? _____

Now give them a name _____

Who is their best player? _____

Pick a neighborhood/city from this list or make up your own:

Bexley	Grove City	Powell
Downtown	Hilliard	Pickerington
Clintonville	Italian Village	Reynoldsburg
Columbus	New Albany	Short North
Dublin	Newark	Upper Arlington
Gahanna	Obetz	Westerville
German Village	Ohio	Worthington
Grandview	Pataskala	

Pick a team name from this column or make up your own:

Big Red	Clippers	Kings
Bishops	Comets	Pacesetters
Blue Birds	Crew	Panthers
Blue Jackets	Dragons	Quest
Buckeyes	Eagles	Queens
Cardinals	Golden Seals	Red Birds
Chill	Jets	Senators

Draw their logo here:

Color Time

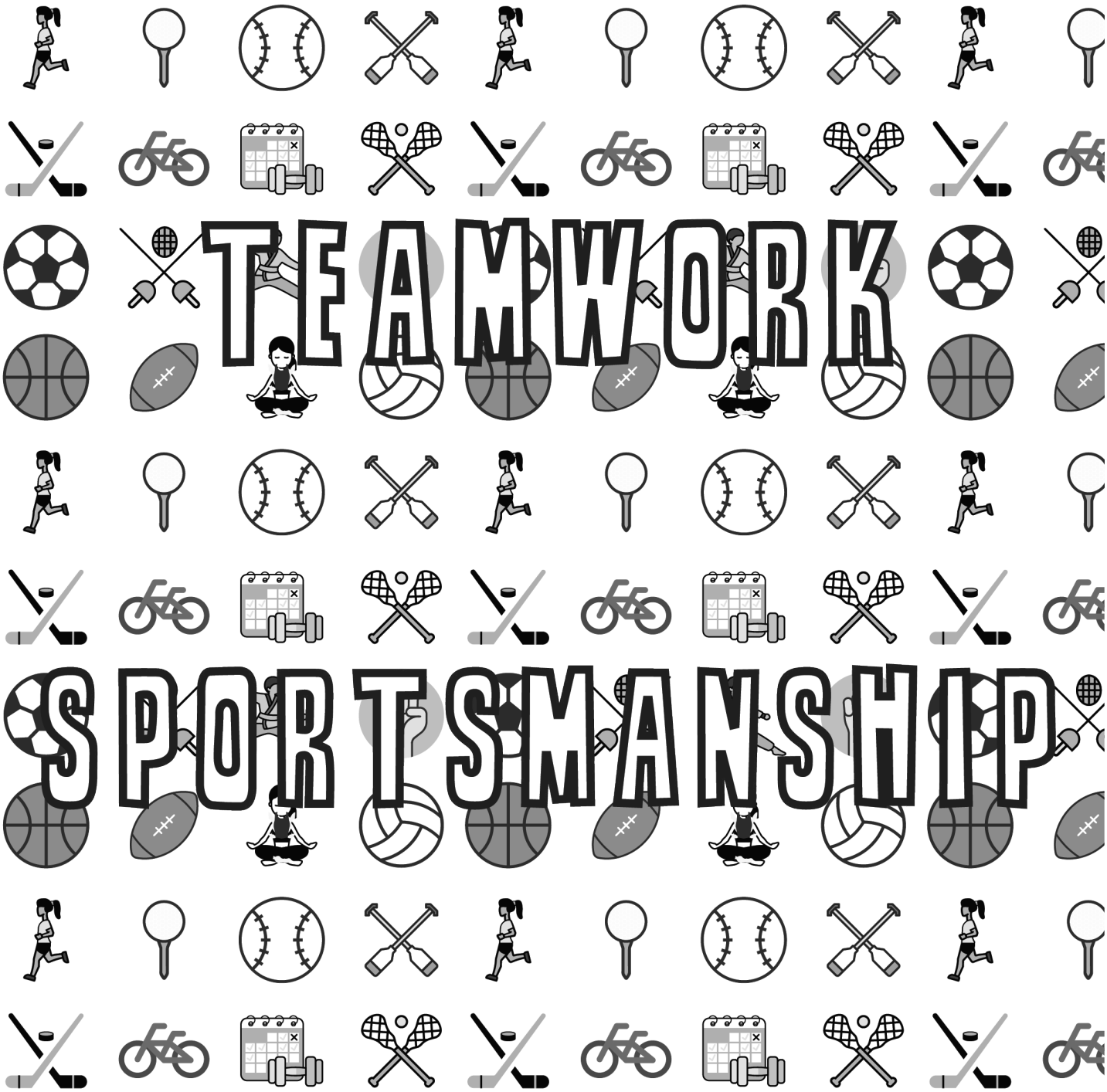

Color this in however you like!

Color Time

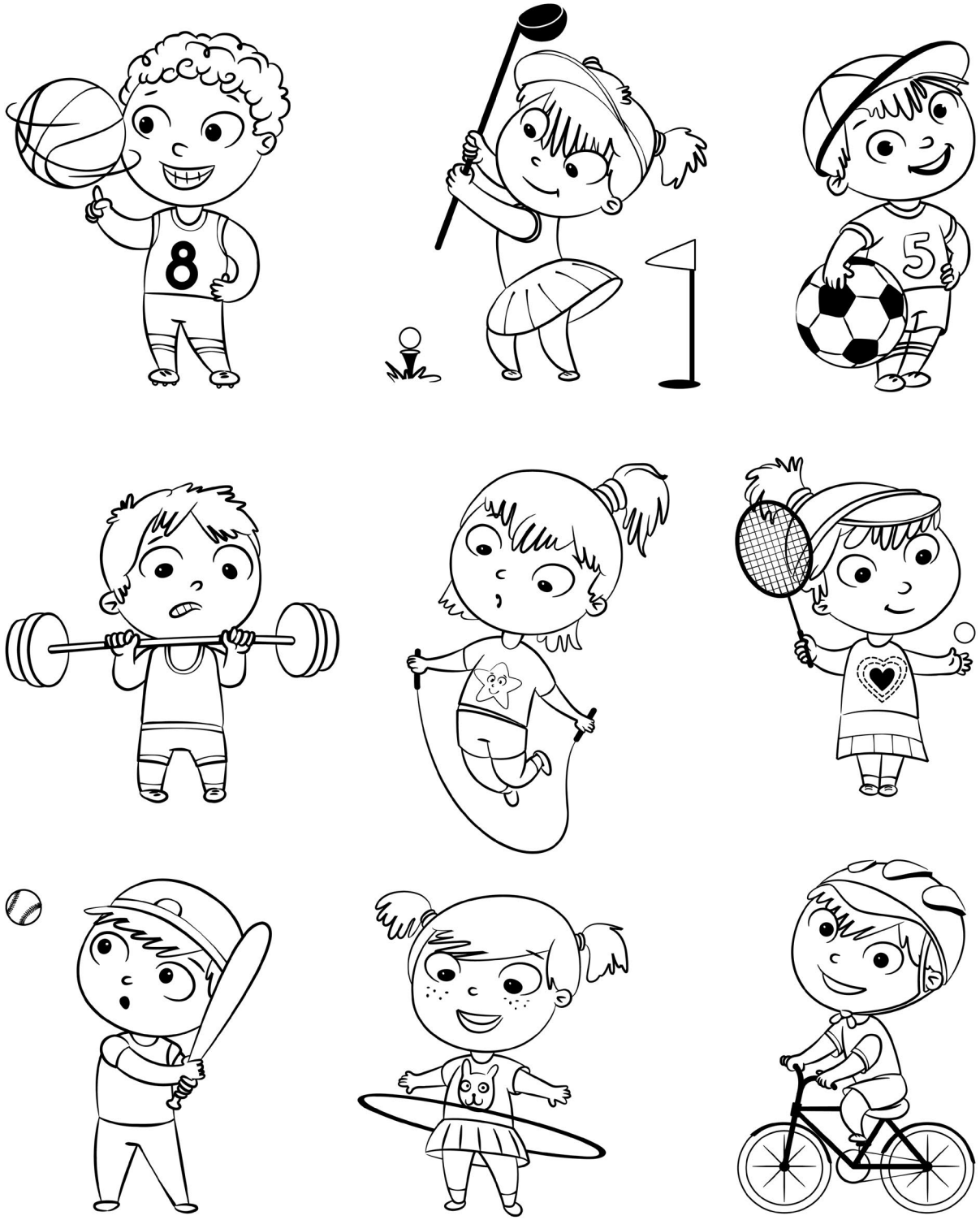

Color this in however you like!

Columbus Sports Favorites

Fill in your favorite thing about sports – teams, athletes and what you like to play!

Who's your favorite team that plays in the Columbus area? _____

What sport do they play? _____

What other teams do you like? _____

Who's your favorite player on a Columbus team? _____

What team do they play for? _____

What number do they wear? _____

What position do they play? _____

What do you like about them? _____

What's your favorite sport to watch? _____

What's your favorite sport to play? _____

What other sports do you play? _____

What do you like about sports? _____

Word Scramble

Unscramble these to reveal words with sports or Columbus connections.

WPREO LAYP _____

ALOG _____

TEASK _____

UYMOTMCIN PCU _____

SKJTECA _____

IHOO TSAET _____

RWCE _____

TYUOH PCMA _____

RIESLPCP _____

Photo Challenge

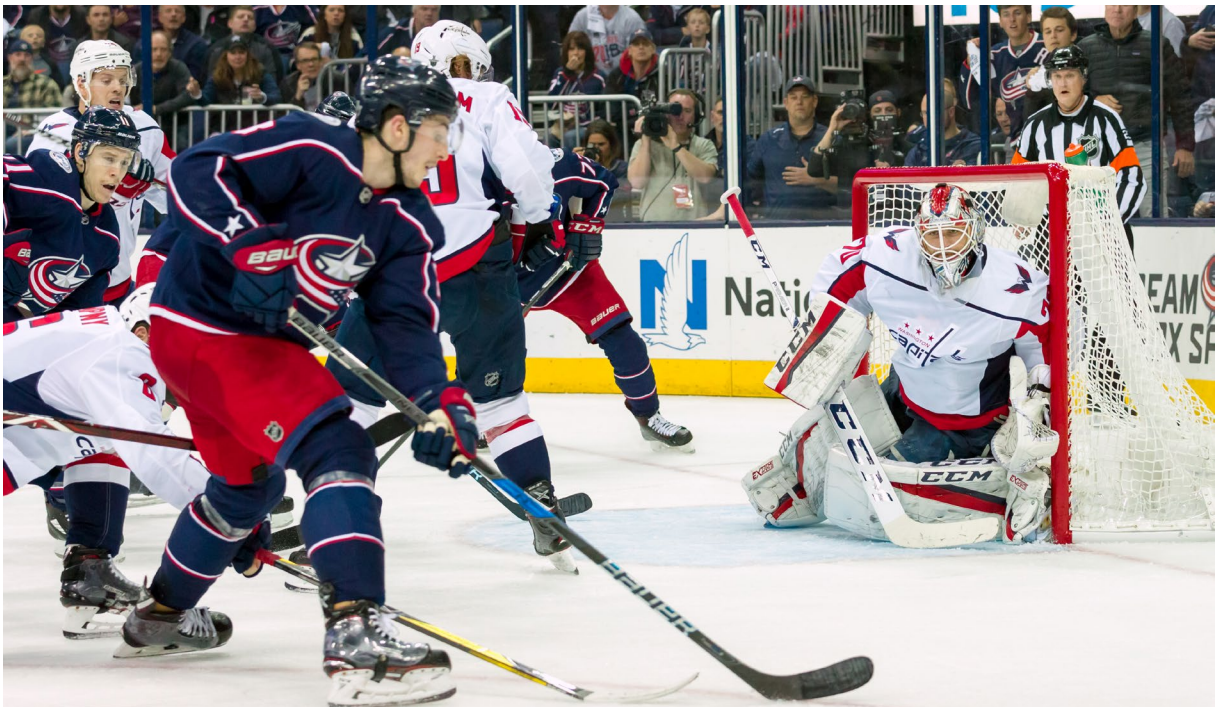

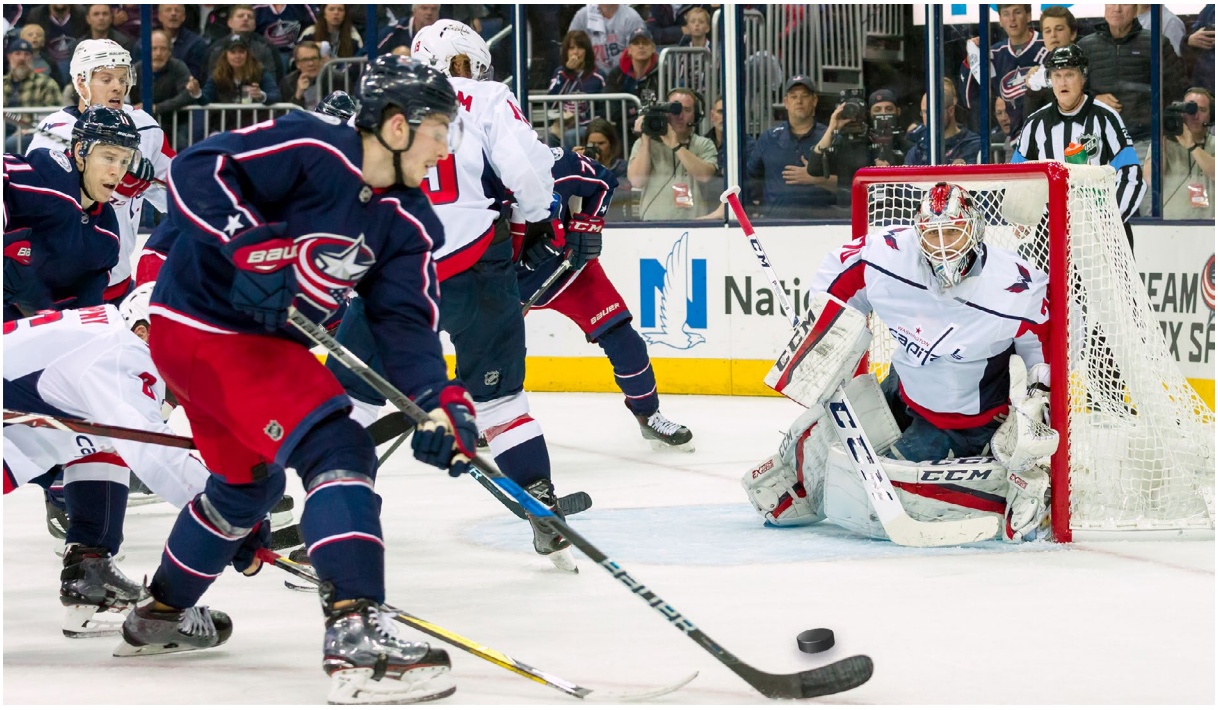

What's different between these two photos?
There are five differences, circle each one you notice.

Photo Challenge

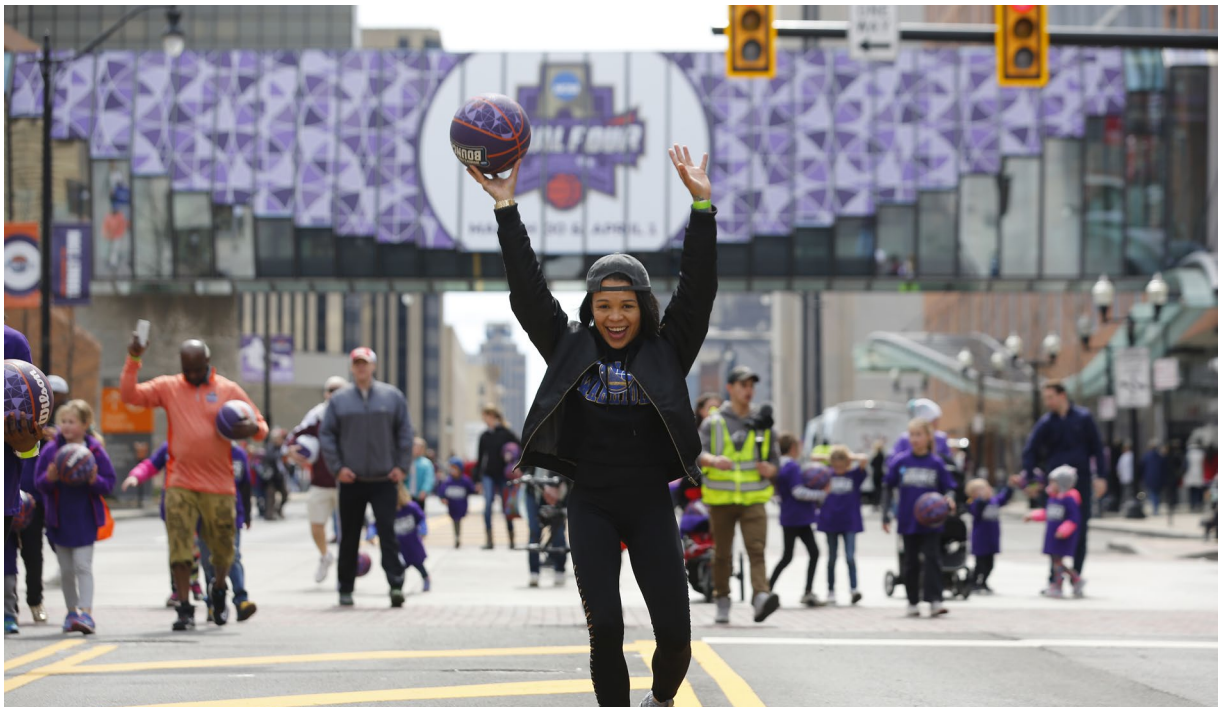

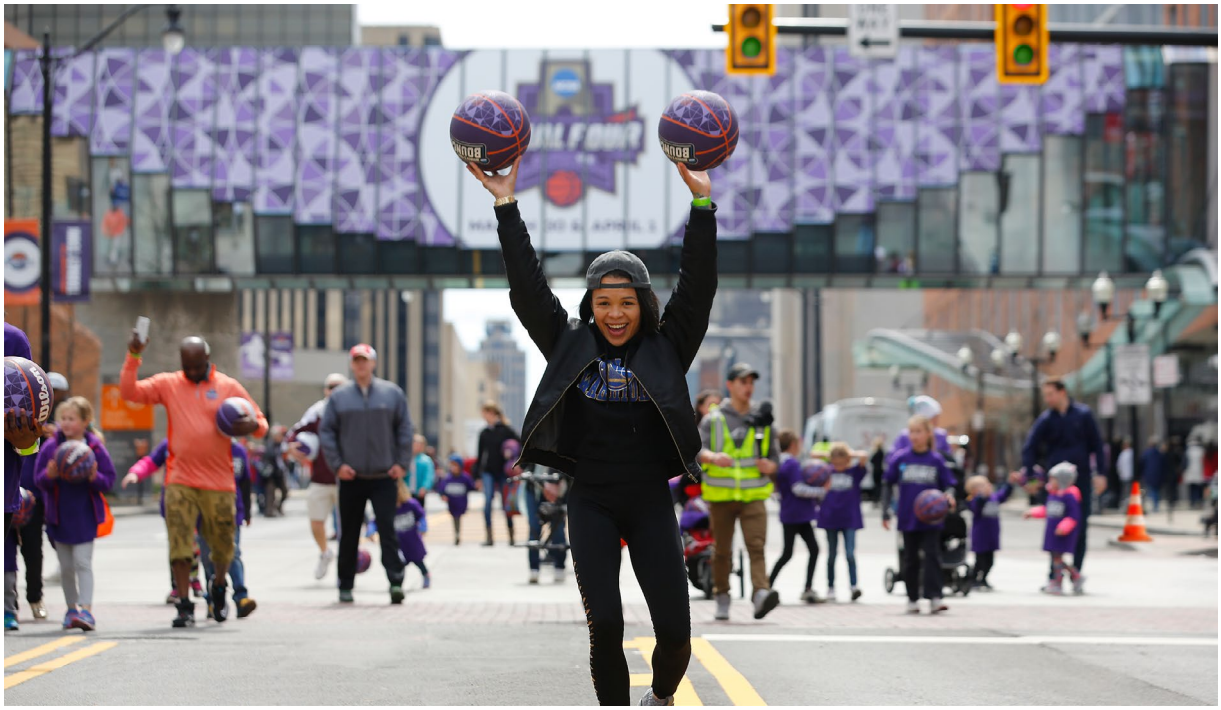

What's different between these two photos?
There are five differences, circle each one you notice.

Photo Challenge

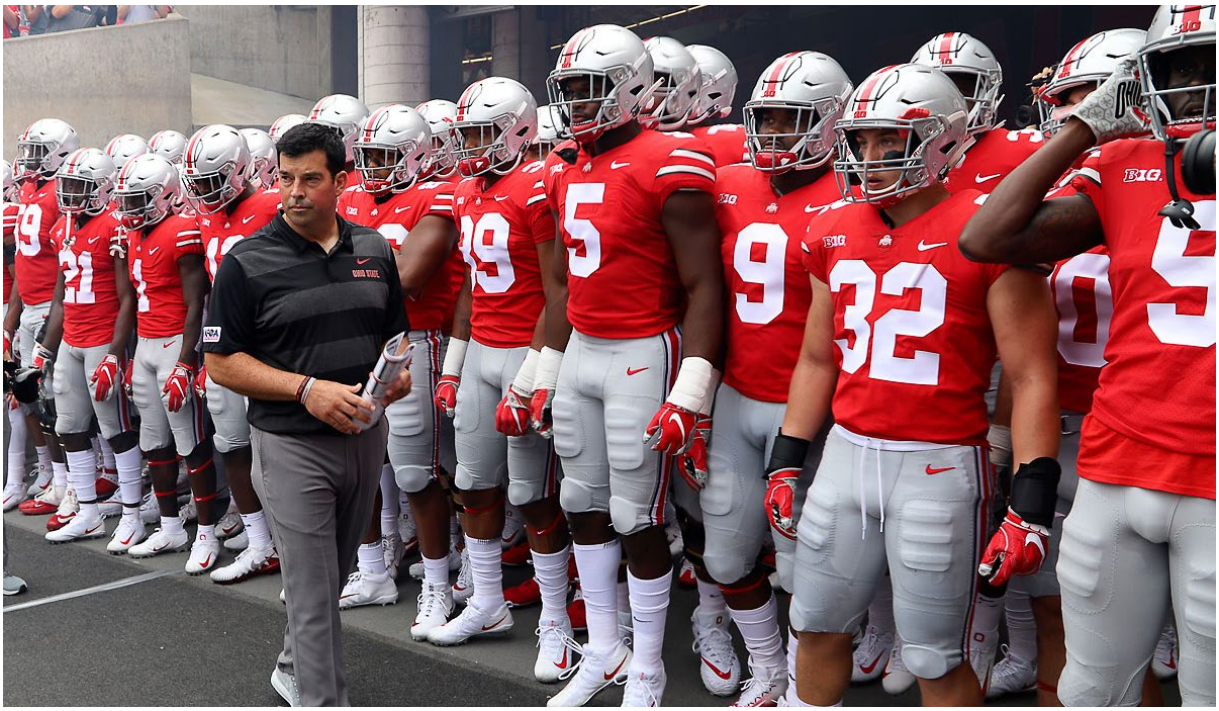

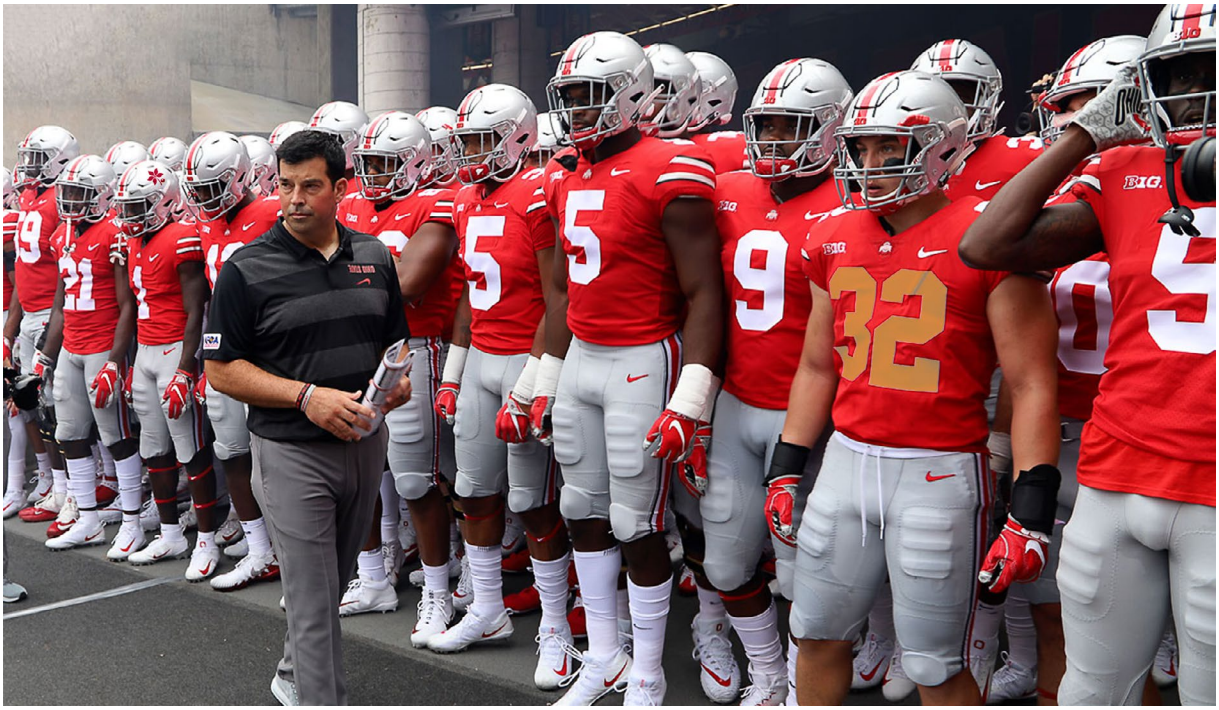

What's different between these two photos?
There are five differences, circle each one you notice.

Answer Guide

Maze

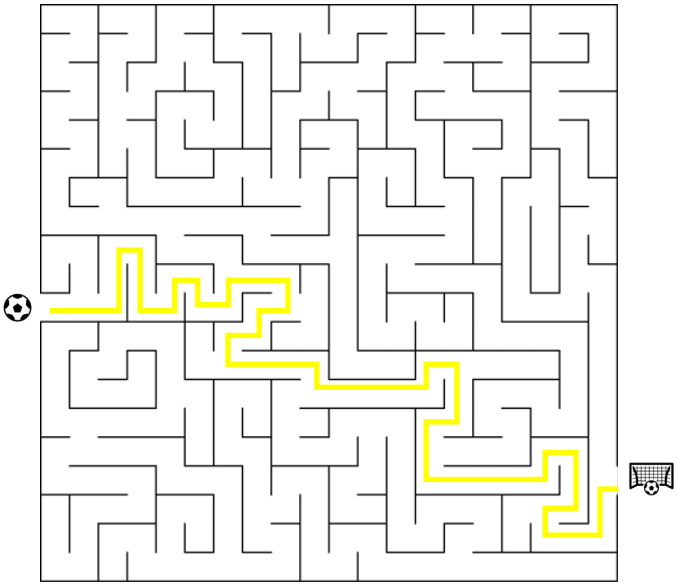

Columbus Sports Math

1. 10 goals, 2. Four hotels, 3. 26 goals, 4. .375 batting average, 5. 140 seconds, 6. Six hot dogs with $1 left over, 7. 20 miles

Word Search

K	R	L	B	L	U	E	J	A	C	K	E	T	S
L	Y	O	E	U	K	B	A	S	E	B	A	L	L
Y	E	I	O	E	M	C	O	M	E	T	S	O	E
L	M	A	U	L	A	B	S	T	A	D	I	U	M
L	O	H	I	O	C	G	E	C	E	Y	C	A	L
A	H	O	C	K	E	Y	L	S	U	W	R	E	D
B	C	A	P	A	N	T	H	E	R	S	E	S	E
T	E	C	O	L	A	E	L	F	S	B	W	R	R
E	E	B	W	T	C	L	I	P	P	E	R	S	G
K	C	O	L	U	M	B	U	S	K	S	L	I	I
S	S	U	S	M	O	F	I	E	L	D	H	U	B
A	U	L	C	H	A	M	P	I	O	N	S	C	S
B	G	P	N	K	F	O	O	T	B	A	L	L	S
M	O	B	U	C	K	E	Y	E	S	K	E	S	L

Word Scramble

POWER PLAY
GOAL
SKATE
COMMUNITY CUP
JACKETS
OHIO STATE
CREW
YOUTH CAMP
CLIPPERS

Photo Challenge

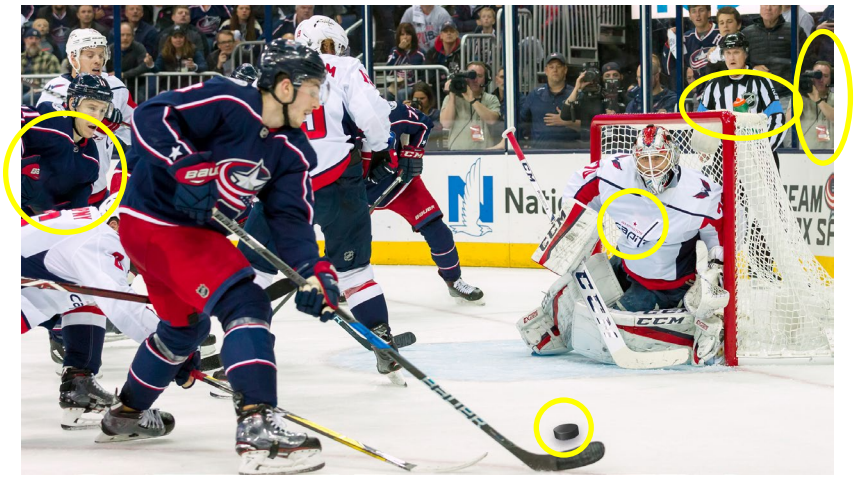

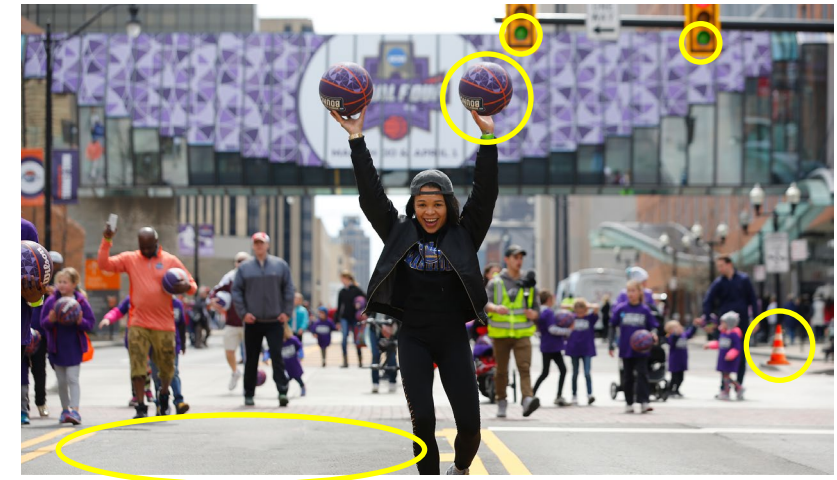

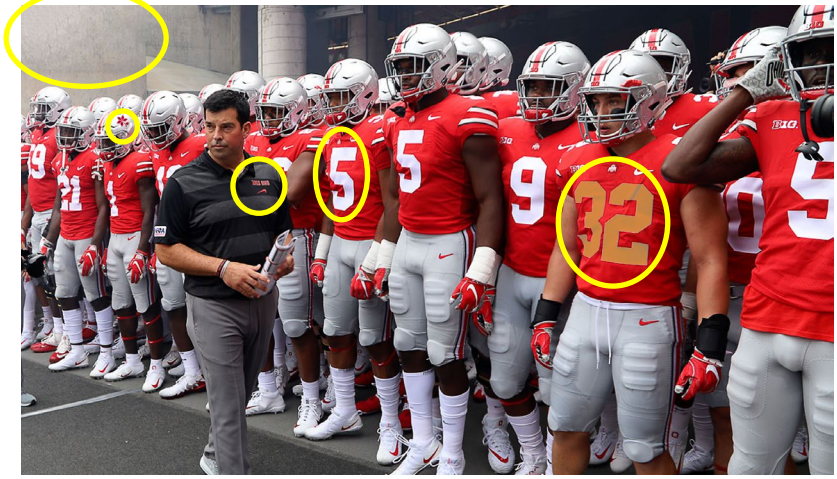

GREATER
COLUMBUS
SPORTS ★ COMMISSION

Come play with US!
columbussports.org